Fractions 1

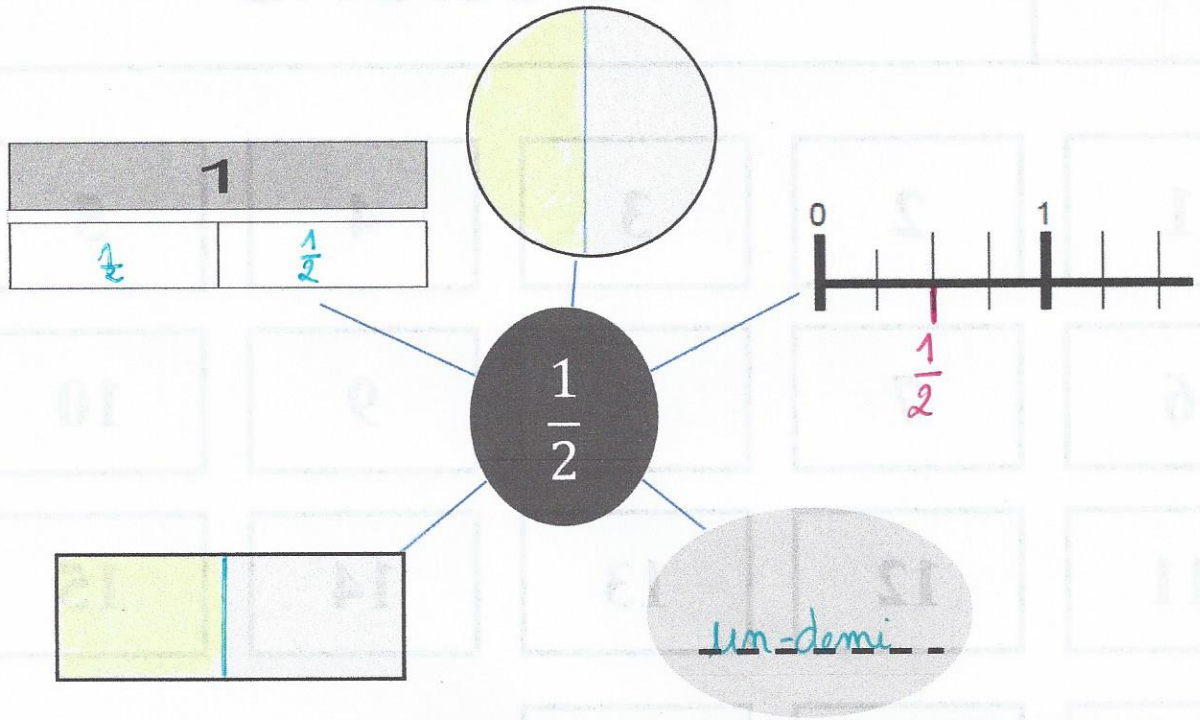

Fractions 2

Colorie les fractions demandées :

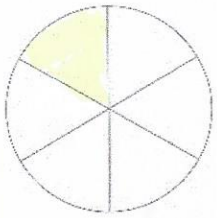

$\frac{1}{6}$

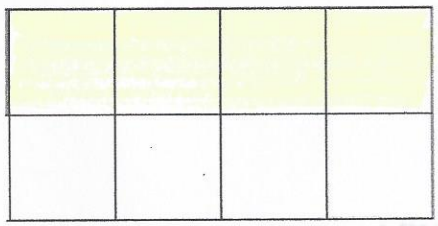

$\frac{4}{8}$

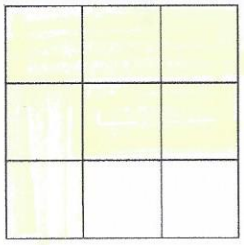

$\frac{7}{9}$

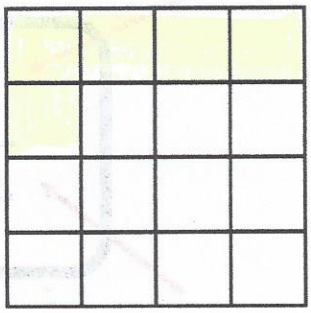

$\frac{5}{16}$

Fractions 3

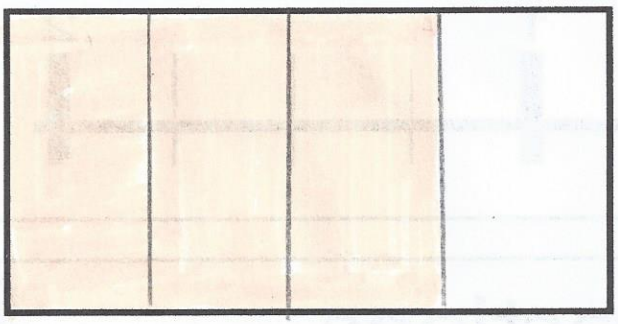

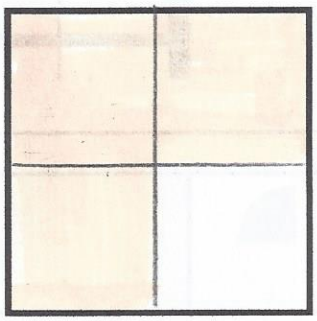

Partage chaque figure en quatre parties égales puis colorie la fraction correspondant à $\frac{3}{4}$:

Fractions 4

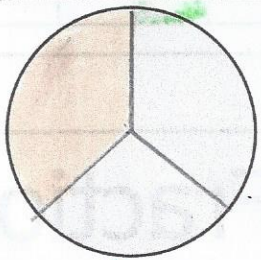

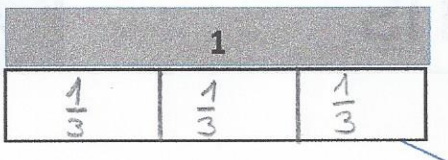

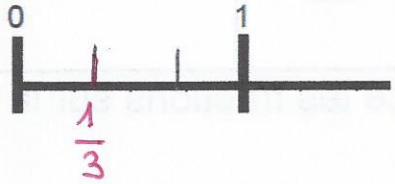

$\frac{1}{3}$

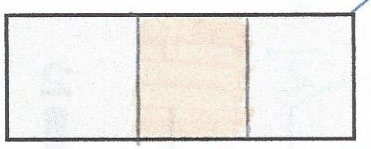

un-tiers

Fractions 5

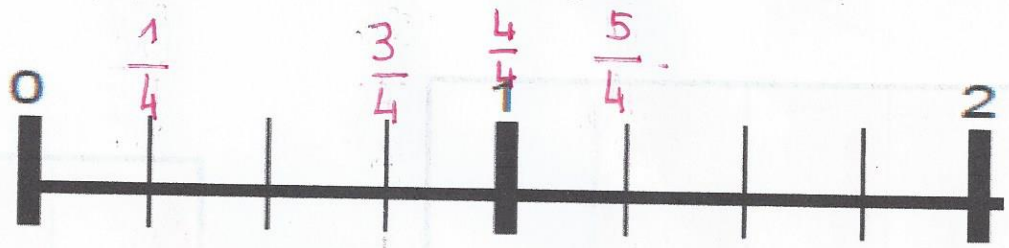

Place les fractions sur la droite graduée :

$$\frac{3}{4};\frac{1}{4};\frac{5}{4};\frac{4}{4}$$

Fractions 6

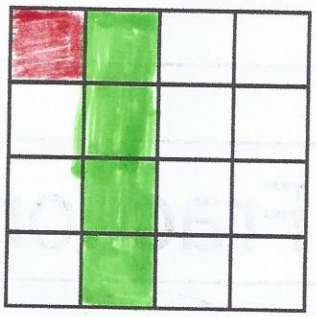

Sur la figure : colorie $\frac{1}{16}$ du carré en rouge + colorie $\frac{4}{16}$ en vert :

Fractions 7

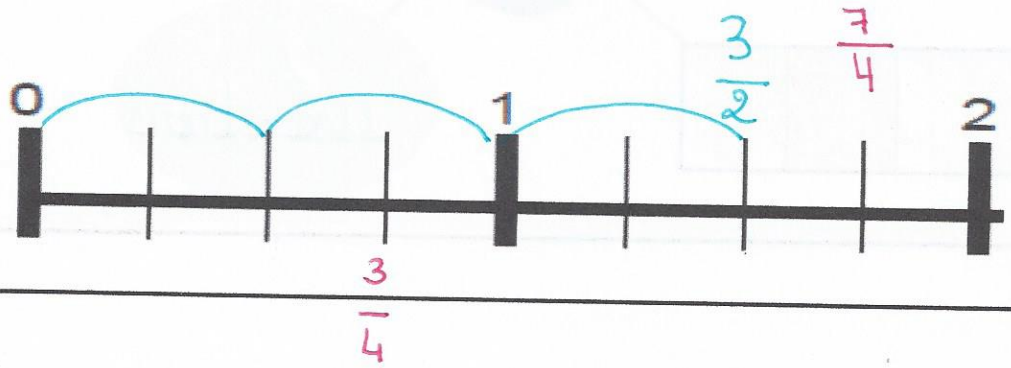

Place les fractions sur la droite graduée :

$$\frac{7}{4};\frac{3}{2};\frac{3}{4}$$